Thursday

PRINTING OPTIONAL

Grade 1

March 23rd - 27th, 2020

Name:_____ **Thursday Spalding Work**

Directions: Listen to each word as it is read to you. Write words 1-27 one time each. You do not need to write the markings or rules. Words should be written in syllables and in your **best handwriting**.

_____ We have read for 20 minutes tonight. (Parent, please sign/initial)

Thursday Math Journal:

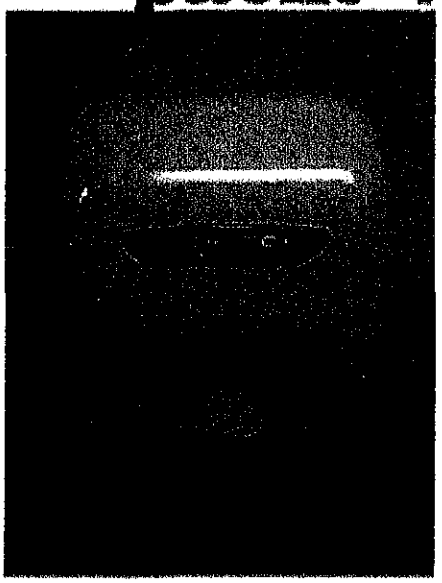

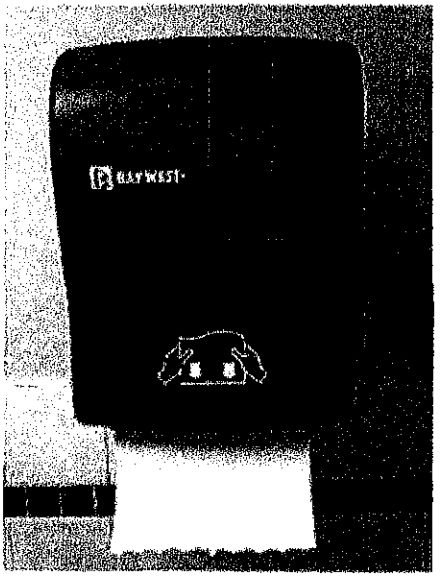

Would you Rather…

Install and maintain an electric hand dryer *or* a paper towel dispenser in a public washroom?

h/t @HRSBmathematics

Defend your answer.

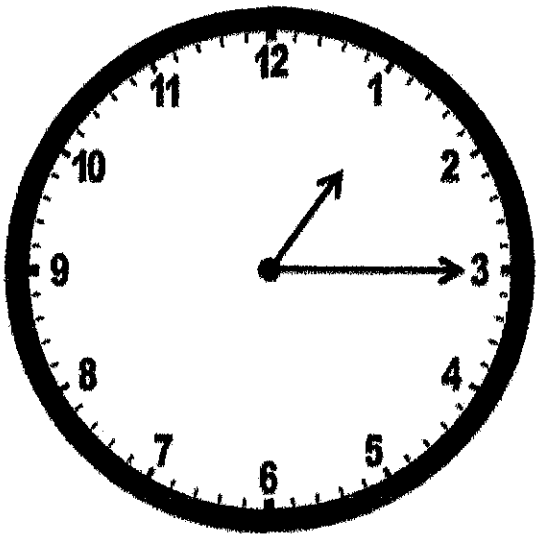

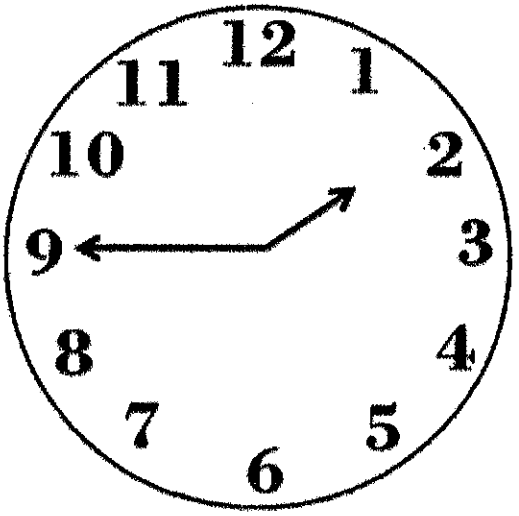

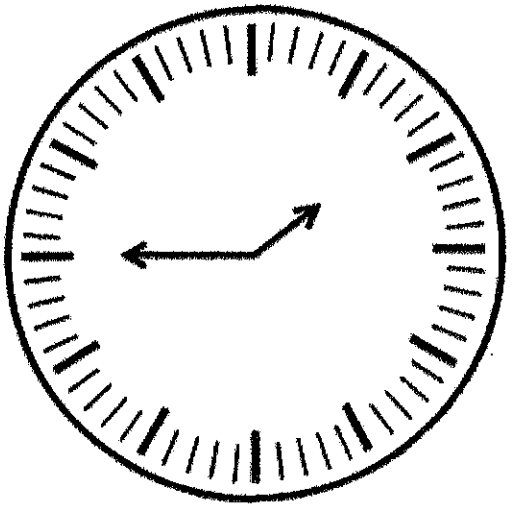

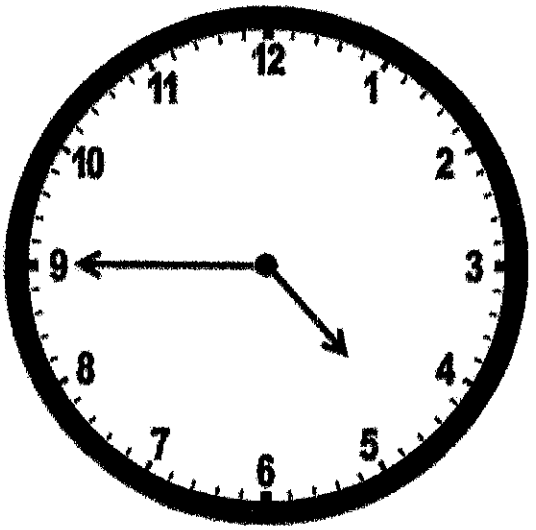

Thursday math puzzle

Find a reason each item does not belong. Defend and explain your answer.

Name _____

Fill in the 120 Chart

1									
									120

Name _____

B

Part Part Whole

Finish the ways to make each number.

7

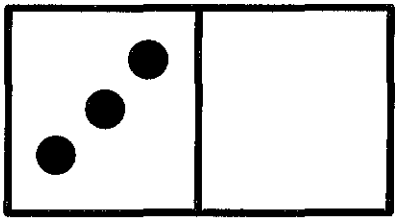

____ and ____

5

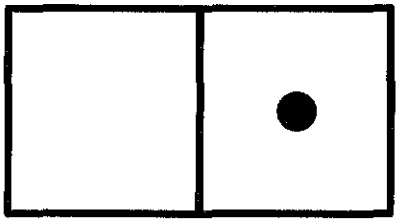

____ and ____

8

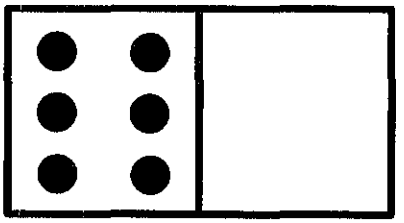

____ and ____

4

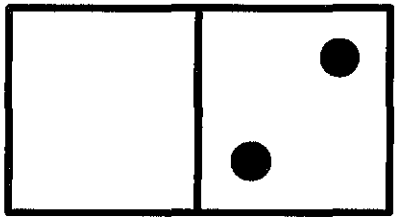

____ and ____

9

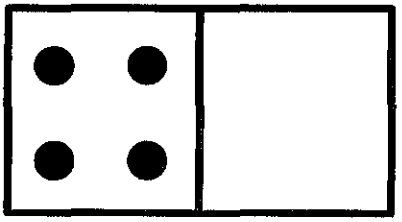

____ and ____

6

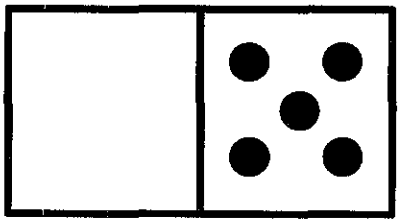

____ and ____

This was: Easy Just Right Hard
(Circle one)

Leaves have texture too!
Use a crayon to do a rubbing
of a leaf.